Clocking In

Activity Sheet

Name: _____ Class: _____

Write the digital time below each clock.
The first one is done for you.

1

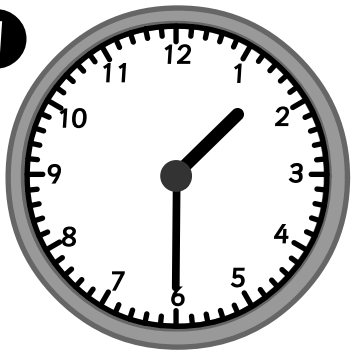

1:30

2

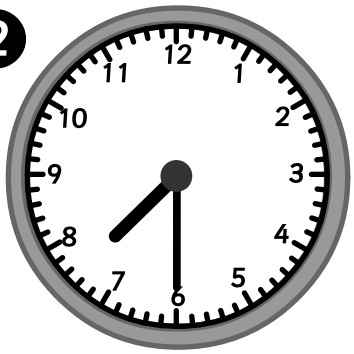

3

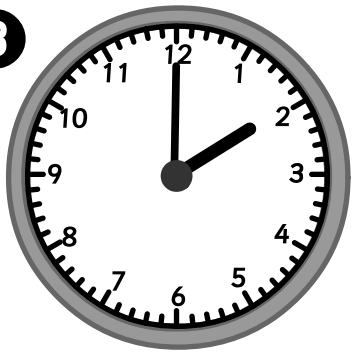

4

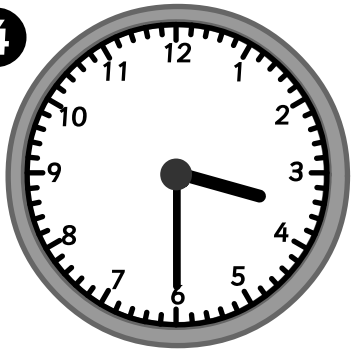

5

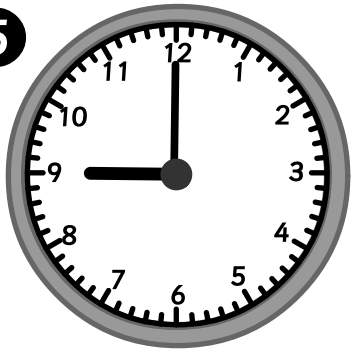

6

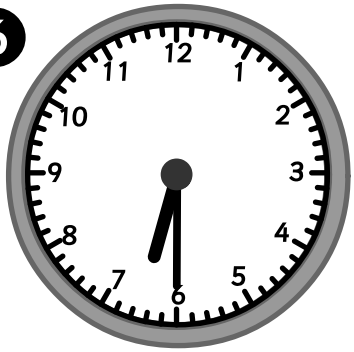

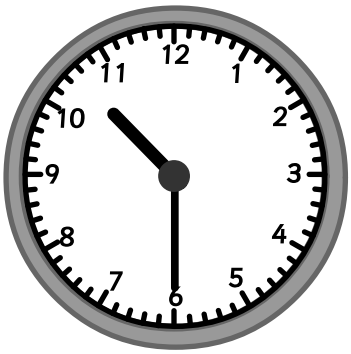

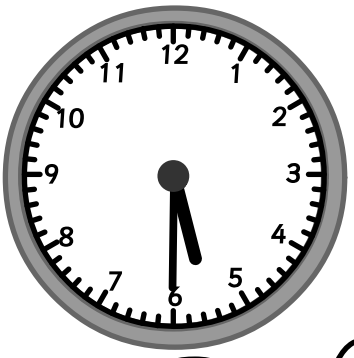

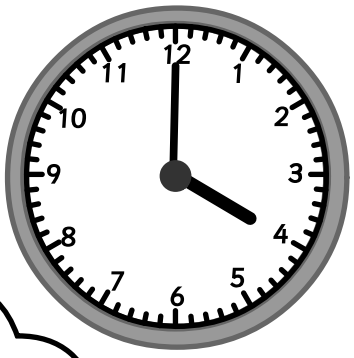

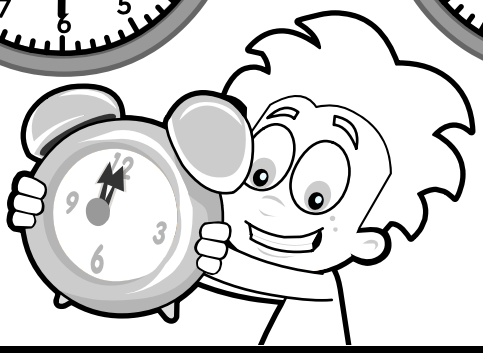

Match the time to the clock.

five thirty

four o'clock

ten thirty

© Edmentum